Criteria Cognitive Aptitude Style Free Test

Questions Booklet

Instructions

This numerical reasoning test comprises **16 questions**, and you will have **8 minutes** in which to correctly answer as many as you can. Calculators are permitted for this test, and it is recommended you have some rough paper to work on.

You will have to work quickly and accurately to perform well in this test. If you don't know the answer to a question, leave it and come back to it if you have time. Each question will have ten possible answers, one of which is correct. If the exact correct answer is not provided, select the closest possible answer.

You can submit your test at any time. If the time limit is up before you click submit the test will automatically be submitted with the answers you have selected. It is recommended to keep working until the time limit is up.

Try to find a time and place where you will not be interrupted during the test. **The test will begin on the next page.**

AssessmentDay
Practice Aptitude Tests

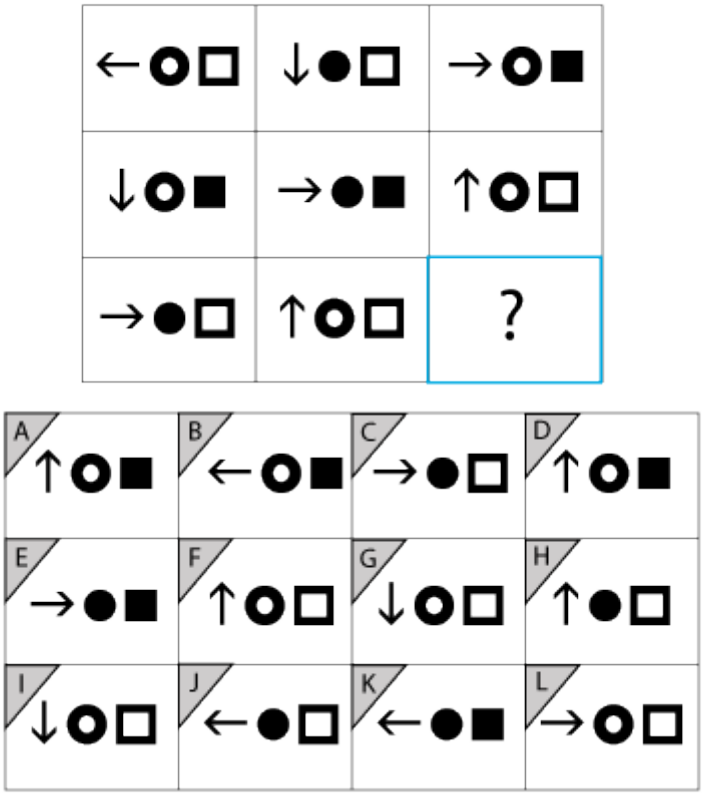

Q1 Choose which one of the options best fits the missing symbol.

A
B
C
D
E
F
G
H
I
J
K
L

Copyright AssessmentDay. Unauthorised copying or distribution in printed, electronic, or any other form in whole or in part, is prohibited without prior written permission from AssessmentDay.
PROTECTED BY COPYSCAPE DO NOT COPY

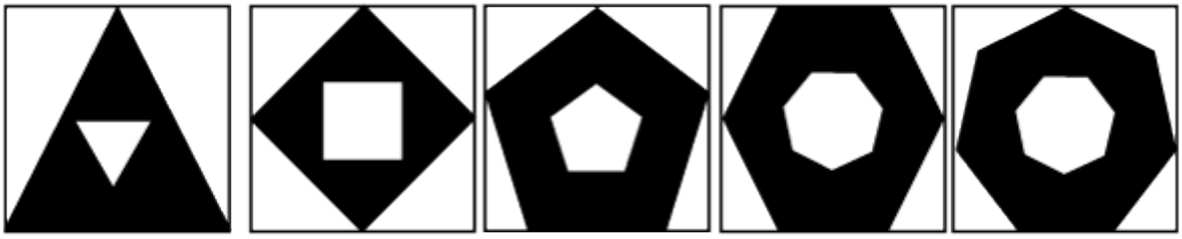

Q2 Which one does not fit the pattern?

A
B
C
D
E

Q3 Choose the word that is opposite, or almost opposite to the word: **RESTRAINT**

Control
Curtailment
Restriction
Subtly
Abandon

Q4 Choose the word that is opposite, or almost opposite to the word: **MESS**

Disarray
Order
Clutter
Shambles
Jumble

Copyright AssessmentDay. Unauthorised copying or distribution in printed, electronic, or any other form in whole or in part, is prohibited without prior written permission from AssessmentDay.
PROTECTED BY COPYSCAPE DO NOT COPY

Q5 There are four pipes used to fill a tank at a constant rate. Altogether, the four pipes are able to fill up the tank in 4 hours. The owner wishes to reduce this time taken to 2 hours. How many more pipes filling up the tank at a constant rate will they need to install?

1
2
3
4
5
6

Q6 Cherry is to blossom as:

Checkout is to purchase
Protein is to shake
Paint is to mix
Paper is to book

Q7 It takes Abbey 30 minutes to walk from Home to Work at a constant pace of 3mph. Abbey wants to reduce this time to 15 minutes. How much faster must Abbey walk?

1mph faster
2mph faster
3mph faster
4mph faster
5mph faster
6mph faster

Copyright AssessmentDay. Unauthorised copying or distribution in printed, electronic, or any other form in whole or in part, is prohibited without prior written permission from AssessmentDay.
PROTECTED BY COPYSCAPE DO NOT COPY

There are a series of 5 objects: scissors, pencil, bottle, apple and banana. They are kept in either one of the three boxes - left, right and centre.

- Each box must contain at least 2 objects.
- The scissors are in the right box.
- The apple and banana are in the box next to one with the bottle.
- The pencil is in the left box.
- The bottle is in the same box with the pencil.

Q8 The sixth object, a coin, is placed in one of the three boxes. Which box is it placed in?

Left
Centre
Right

Q9 There are three numbers: 4, 26 and 18. A fourth number creates a group average of 12. What is this fourth number?

0
3
8
12
14

Copyright AssessmentDay. Unauthorised copying or distribution in printed, electronic, or any other form in whole or in part, is prohibited without prior written permission from AssessmentDay.
PROTECTED BY COPYSCAPE DO NOT COPY

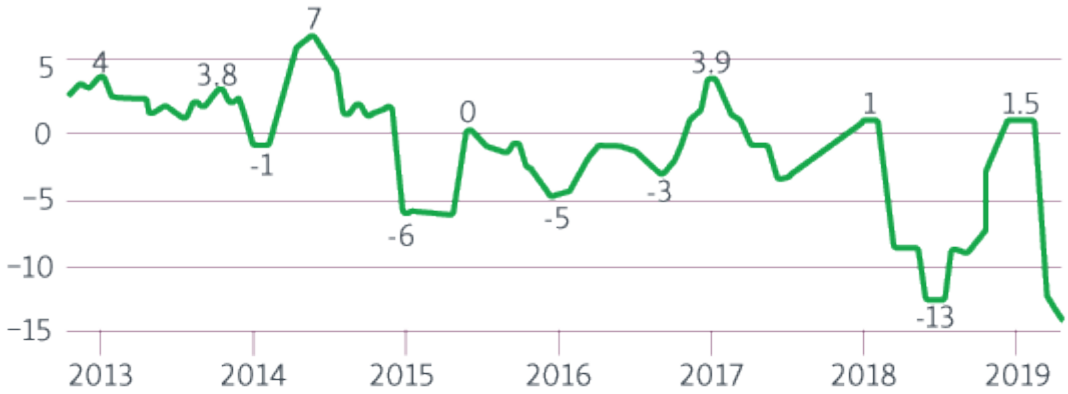

Rail Freight Traffic 2013 - 2019 (Annual change of average price %)

Year	Annual Number of Containers (million)	Overall Freight Moved (million net tonnes km)
2013	2.5	227
2014	3.0	215
2015	16.5	201
2016	18.0	193
2017	225	184
2018	27.5	172
2019	39.0	165

Q10 In 2016, Metal accounts for 8% of Freight Moved and 5% of containers. What was the average Freight Moved per container for Metal?

11.16 tonnes
13.16 tonnes
15.16 tonnes
17.16 tonnes
19.16 tonnes

Copyright AssessmentDay. Unauthorised copying or distribution in printed, electronic, or any other form in whole or in part, is prohibited without prior written permission from AssessmentDay.
PROTECTED BY COPYSCAPE DO NOT COPY

9 / 36 / 81 / ? / 225

Q11 Complete the sequence.

100
121
144
169
196

Copyright AssessmentDay. Unauthorised copying or distribution in printed, electronic, or any other form in whole or in part, is prohibited without prior written permission from AssessmentDay.
PROTECTED BY COPYSCAPE DO NOT COPY

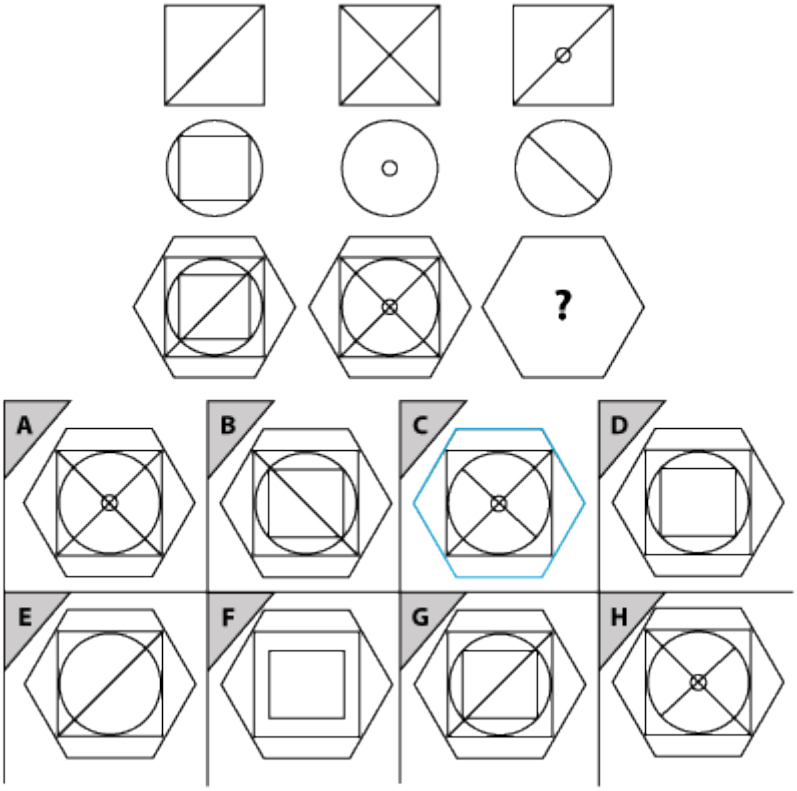

Q12 Please select the answer that completes the matrix.

A
B
C
D
E
F
G
H

Copyright AssessmentDay. Unauthorised copying or distribution in printed, electronic, or any other form in whole or in part, is prohibited without prior written permission from AssessmentDay.
PROTECTED BY COPYSCAPE DO NOT COPY

Q13 The arrival of Aphrodite's exquisite beauty is best _____ in Botticelli's The Birth of Venus.

Exemplified
Adjusted
Chosen
Increased
Pursued

Q14 The clerk must have _____ the files as they could not be found where we thought they were.

Proposed
Conceived
Filed
Treaded
Misplaced

Copyright AssessmentDay. Unauthorised copying or distribution in printed, electronic, or any other form in whole or in part, is prohibited without prior written permission from AssessmentDay.
PROTECTED BY COPYSCAPE DO NOT COPY

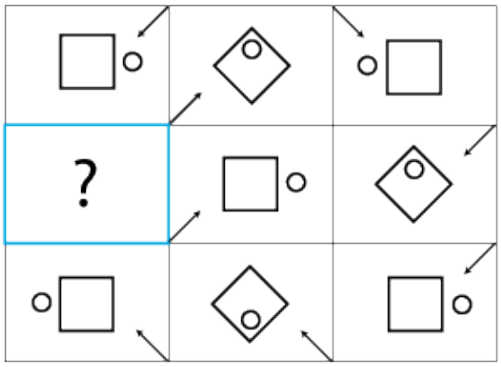

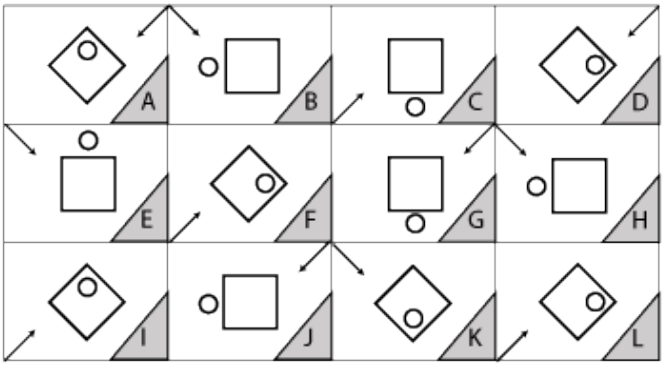

Q15 Choose which one of the options best fits the missing symbol.

A
B
C
D
E
F
G
H
I
J
K
L

Q16 Espresso sells for $1.30 and Caffe Latte sells for $2.40. How many more Espressos can you buy than Caffe Lattes with $31.20?

7
8
9
10
11

Copyright AssessmentDay. Unauthorised copying or distribution in printed, electronic, or any other form in whole or in part, is prohibited without prior written permission from AssessmentDay.
PROTECTED BY COPYSCAPE DO NOT COPY

-- End of Test --

Copyright AssessmentDay. Unauthorised copying or distribution in printed, electronic, or any other form in whole or in part, is prohibited without prior written permission from AssessmentDay.

PROTECTED BY COPYSCAPE DO NOT COPY